Thakur Educational Trust's (Regd.)

Thakur Vidya Mandir High School & Jr. College

(ISO 9001:2008 CERTIFIED)

Pre-Primary Section

1st Semester Exam 2015 - 2016

Name : _____ Roll No._____ Std/Div.: **Sr.K.G.**____

Subject : **English** Date : **07/10/2015** Marks : **20**

Q.1. Match the cursive capital letter with the cursive small letter. **(2½ Marks)**

1)	Y	i
2)	S	e
3)	J	y
4)	I	s
5)	E	f

Q.2. Circle the correct picture for the given letter. **(1½ Marks)**

1)	B	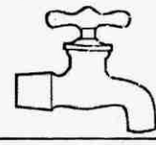	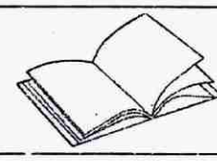
2)	J	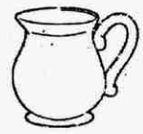	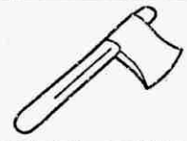
3)	R	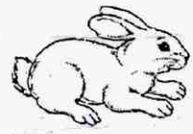	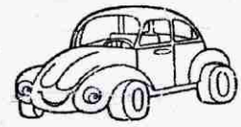

Q.3. Fill in the missing cursive letters. **(4 Marks)**

1) g _____ _____ j _____ _____

2) r _____ t _____ _____ w _____

Q.4. Match the letter with the correct picture. **(2 Marks)**

1)	L	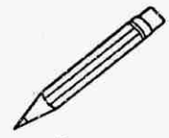
2)	D	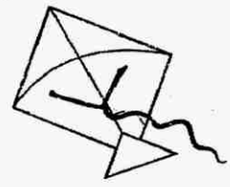
3)	K	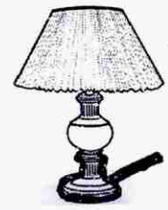
4)	P	

Q.5.

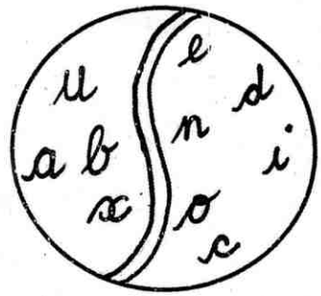

Circle the vowels in the ball. (2½ Marks)

Q.6. Fill in the blanks with the correct consonant. (2 Marks)

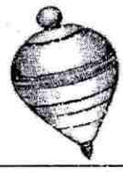 TO____	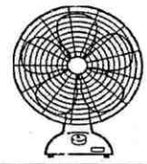 FA____

Q.7. Identify the picture. Choose and circle the correct starting letter of the name of the object. (2 Marks)

1)	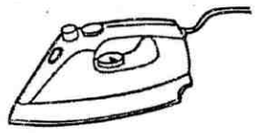	Ll	Ii	Aa
2)	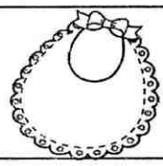	Bb	Pp	Uu
3)	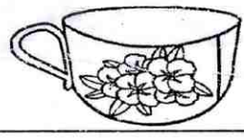	Ee	Cc	Nn
4)	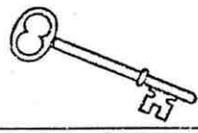	Qq	Tt	Kk

Q.8. Fill in the blank with the correct vowel. (2 Marks)

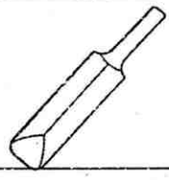 B ____ T	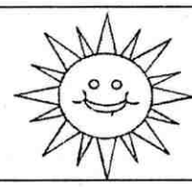 S ____ N

Q.9. Write small cursive letter for the given cursive capital letter. (1½ Marks)

1) M _____

2) A _____

Best of Luck

Thakur Educational Trust's (Regd.)

Thakur Vidya Mandir High School & Jr. College

(ISO 9001:2008 CERTIFIED)

Pre-Primary Section

1st Semester Exam 2015-2016

Name : _____ Roll No._____ Std/Div.: **Sr.K.G.**_____

Subject : **Math** Date : **08/10/2015** Marks : **20**

Q.1. Write the numeral for the given number names. **(2 Marks)**

a) Twelve - _____ b) Seven - _____

Q.2. Write the number that comes before the given number. **(1 Mark)**

a) _____ 30 b) _____ 15

Q.3. Fill in the missing numbers. **(2 Marks)**

a) 83 _____ _____ 86 _____ 88 _____

Q.4. Count and Write the Tens and Ones. **(2 Marks)**

a)

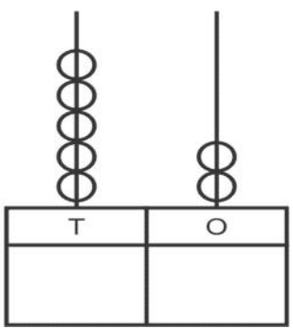

b)

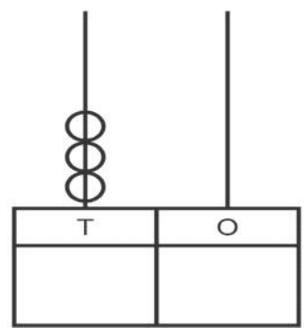

Q.5. Colour the object as per the given ordinal position. **(2 Marks)**

a) 6th -

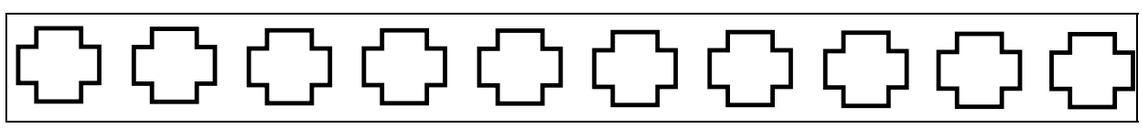

b) 8th -

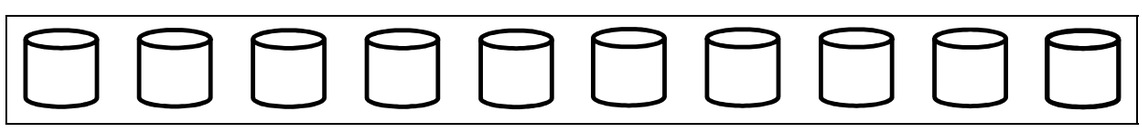

Q.6. Count and Add : **(1½ Marks)**

a)

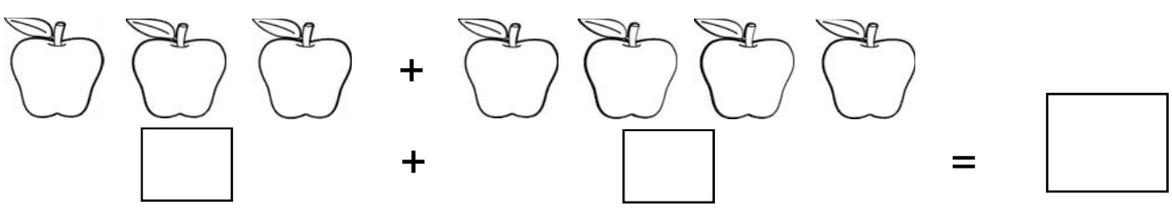

Q.7. Add with the help of number line. **(1 Mark)**

a)

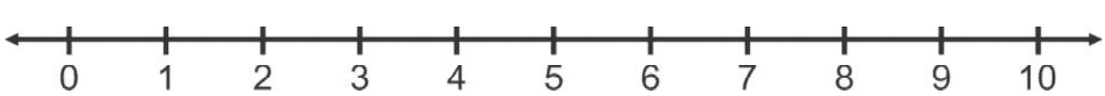

2 + 5 = ☐

Contd…..2/-

Q.8. Write the number names for the following - **(2 Marks)**

a) 11 - _____

b) 20 - _____

Q.9. Write in ascending order . **(1 Mark)**

a) 8, 9, 3, 1 - _____

Q.10. Write the number that comes after the given number. **(1½ Marks)**

a) 69 _____ b) 19 _____ c) 26 _____

Q.11. Subtract with the help of number line. **(1 Mark)**

a)

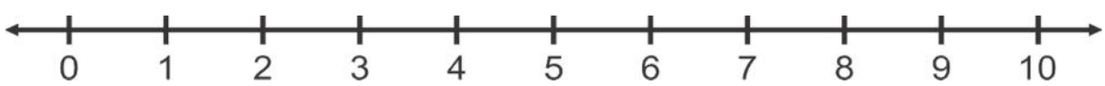

6 - 3 = ☐

Q.12.

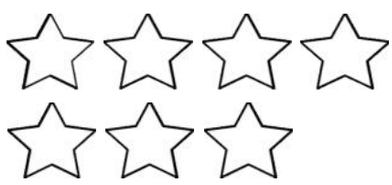

Add the objects and fill in the missing numbers. **(1 Mark)**

a)

4
+
3

_____

_____

Q.13. Write in descending order . **(1 Mark)**

a) 7, 4, 9, 2 - _____

Q.14. Tick R the set that has less objects. **(1 Mark)**

a)

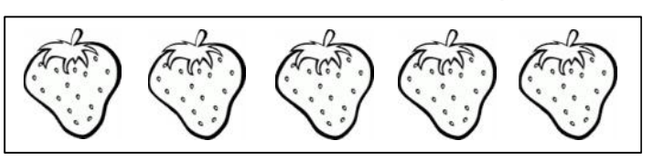

b)

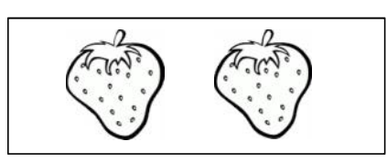

Best of Luck

Thakur Educational Trust's (Regd.)

Thakur Vidya Mandir High School & Jr. College

(ISO 9001:2008 CERTIFIED)

Pre-Primary Section

1st Semester Exam 2015 - 2016

Name : _____ Roll No._____ Std/Div.: **Sr.K.G.**____

Subject : **E.V.S.** Date : **09/10/2015** Marks : **20**

Q.1. Match the animals with their shelter. (1 Mark)

1)

2)

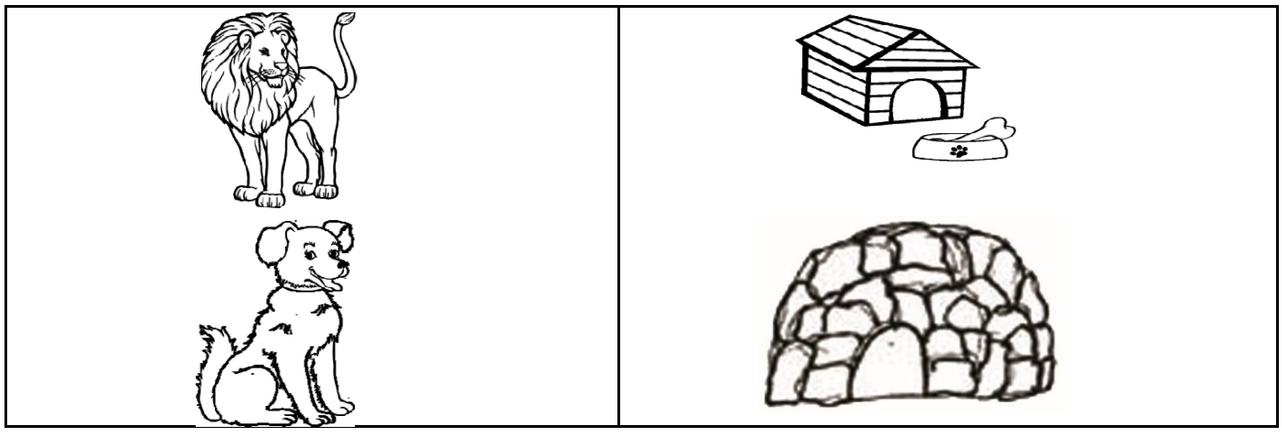

Q.2. Circle the odd picture. (1 Mark)

1)

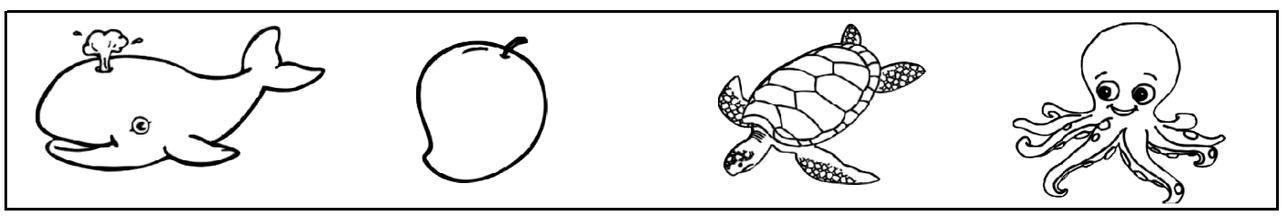

Q.3. Tick ☑ the products given by these animals. (1 Mark)

1)

2)

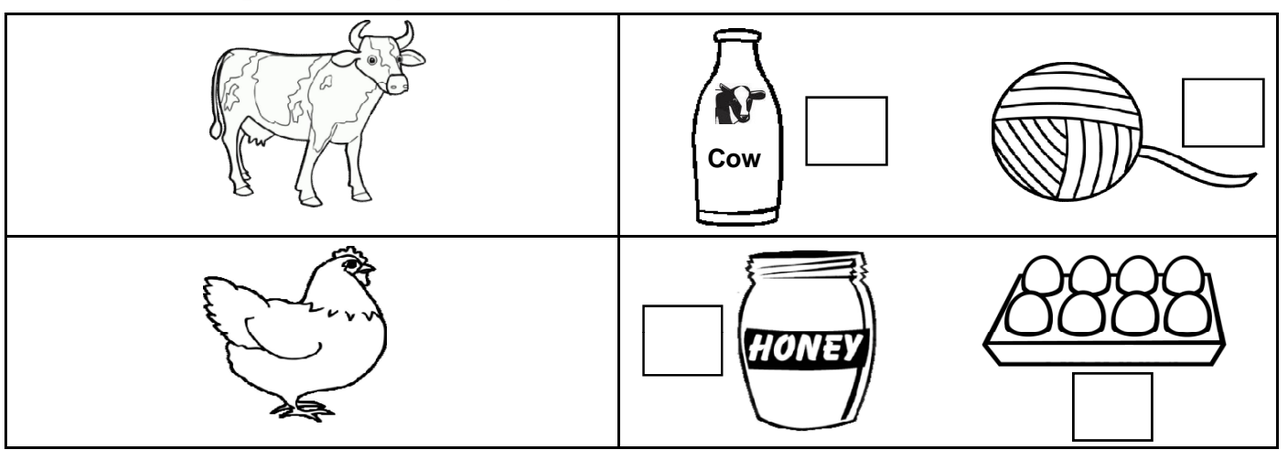

Q.4.

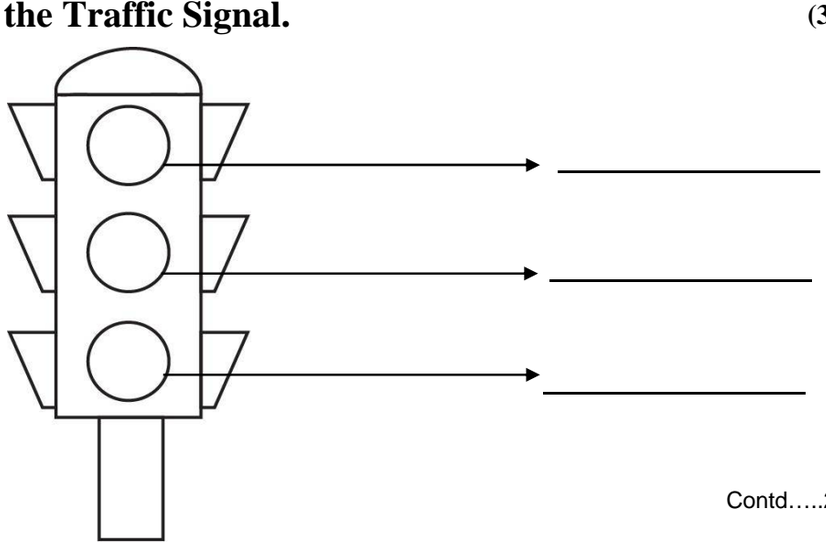

Colour and Label the Traffic Signal. (3 Marks)

Contd…..2/-

Q.5.

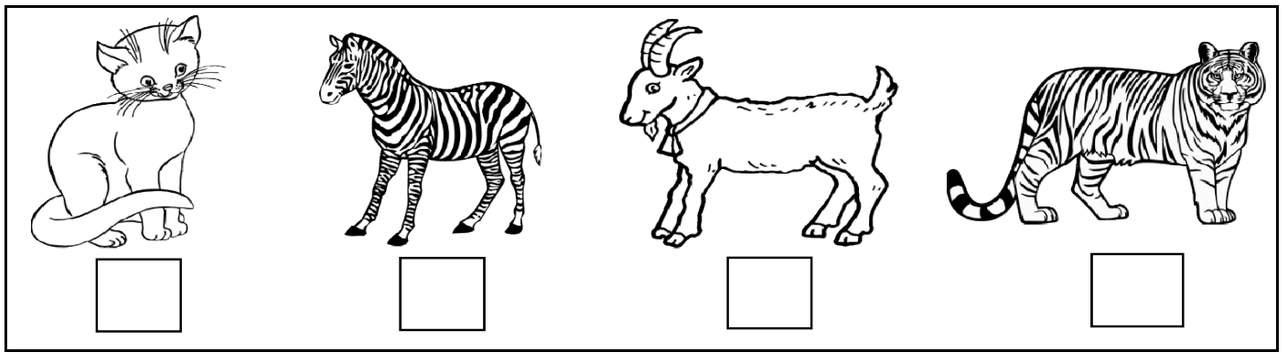

Write [D] for domestic animals and [W] for wild animals. **(2 Marks)**

Q.6.

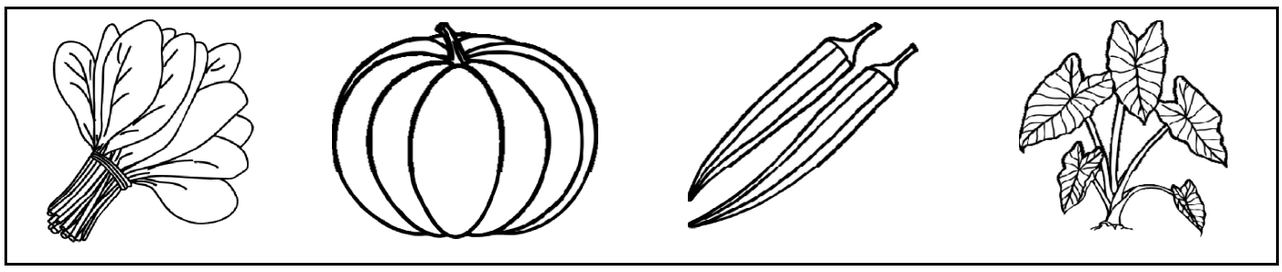

Circle the leafy vegetable and colour the other vegetable. **(2 Marks)**

Q.7.

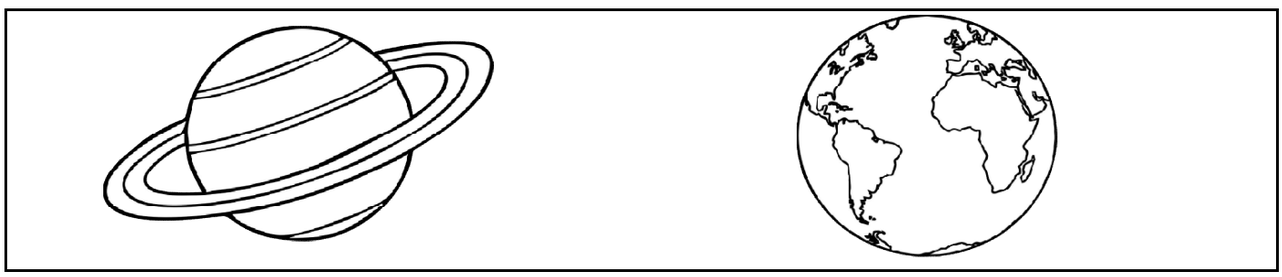

Colour the planet that has a ring around it. **(1 Mark)**

Q.8.

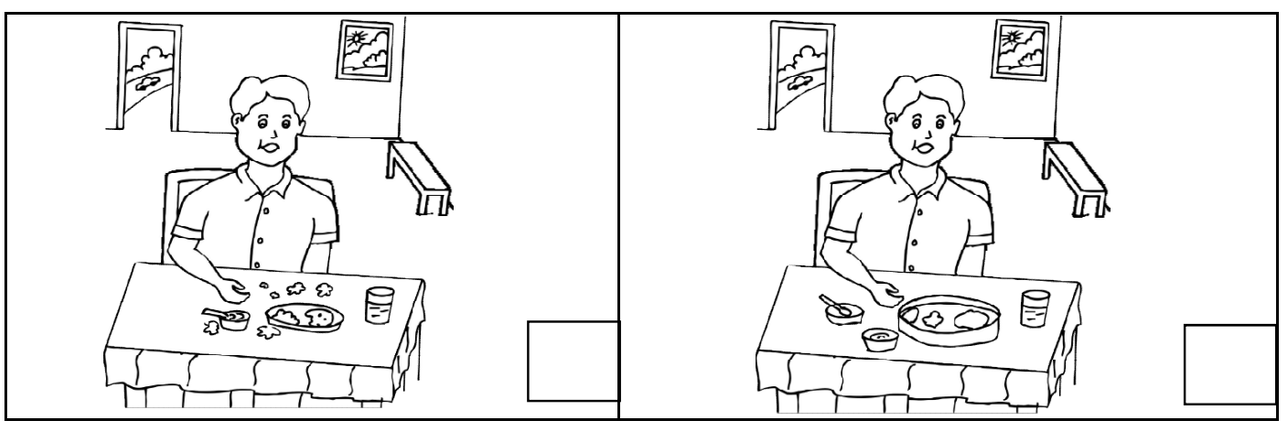

Put tick ☑ for good habit and cross ☒ for bad habit. **(1 Mark)**

Q.9.

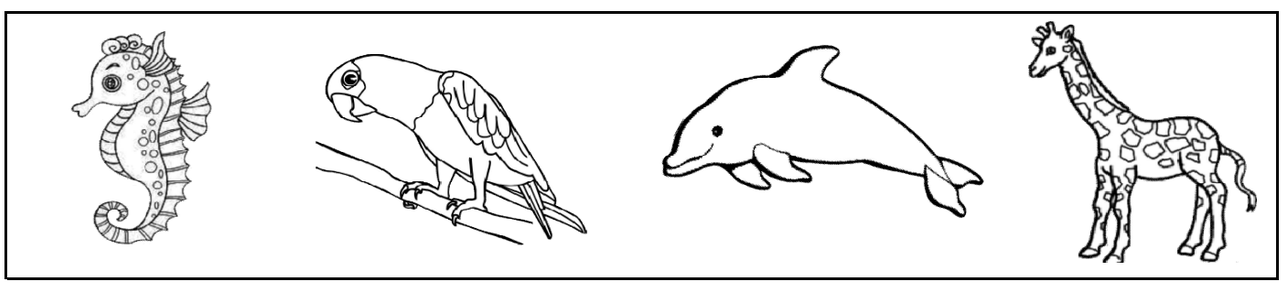

Circle the aquatic animals. **(2 Marks)**

Contd…..3/-

Q.10. Circle the correct polite word. **(1 Mark)**

1)

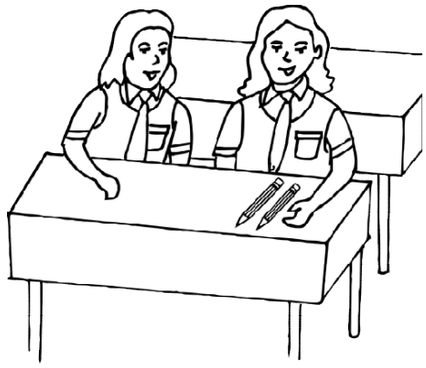

Sorry

Please

You want to borrow a pencil from your friend.

Q.11. Circle the young one of the following animals. **(2 Marks)**

1)

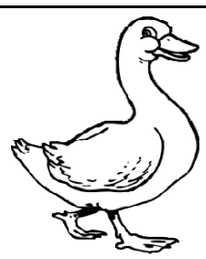

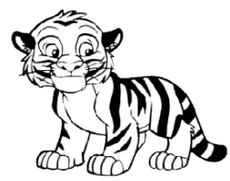

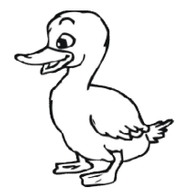

2)

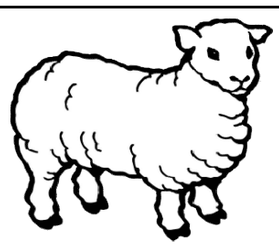

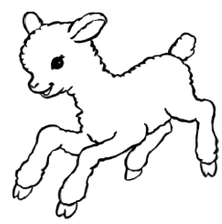

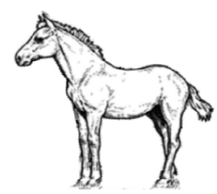

Q.12. Put tick ☑ for the correct answer and cross ☒ for the wrong one.

(3 Marks)

1) 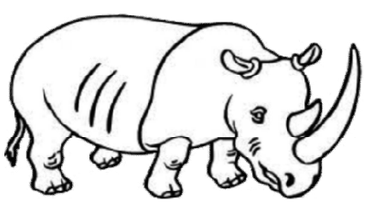 is a domestic animal. ☐

2) 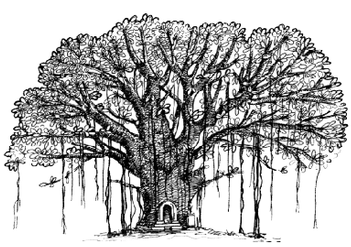 is our national tree. ☐

3) We must keep our classroom clean. ☐

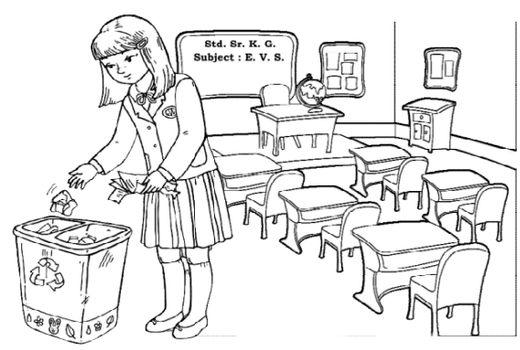

Best of Luck